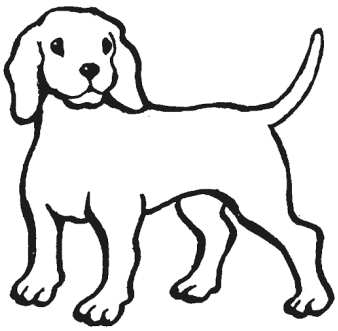

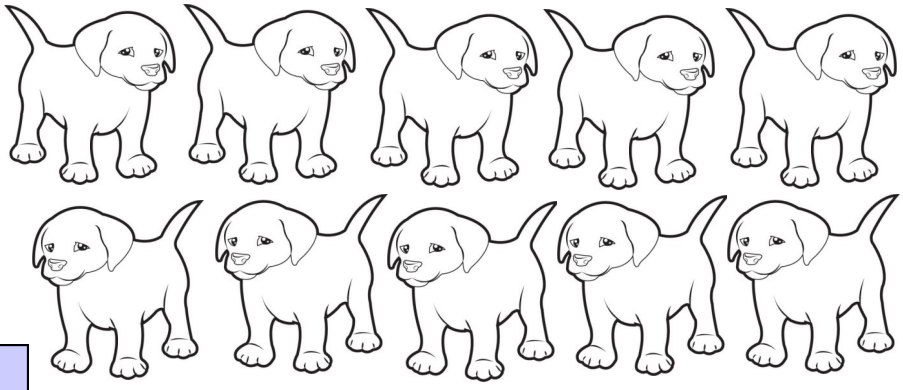

Taking away 2

A dog had **ten** puppies. **Two** puppies went to new homes.

How many puppies were left?

10 - 2 =

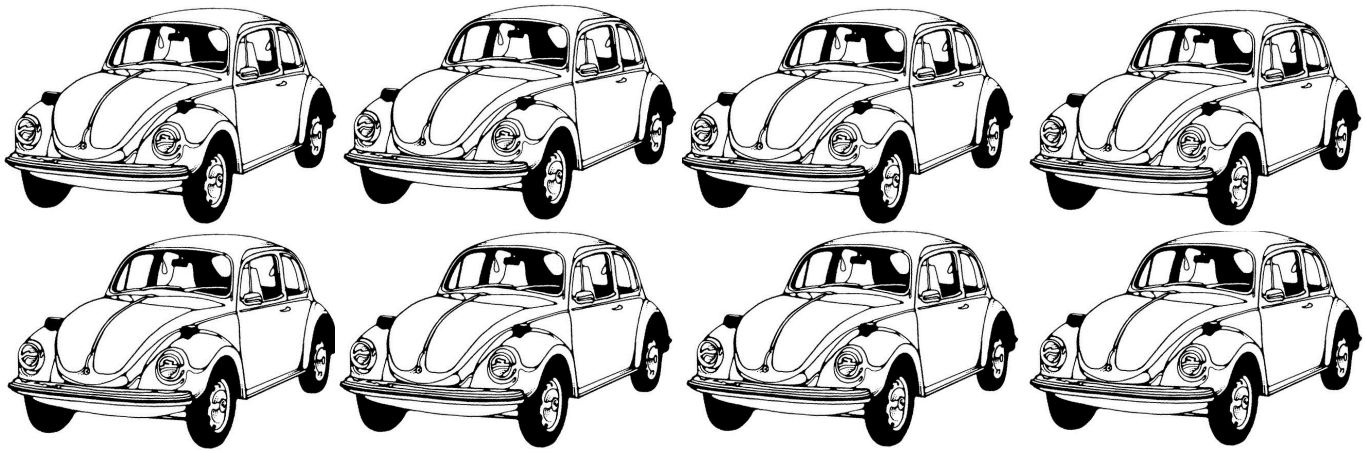

A garage had **eight** cars. **Six** cars were sold. How many cars were left?

8 - 6 =

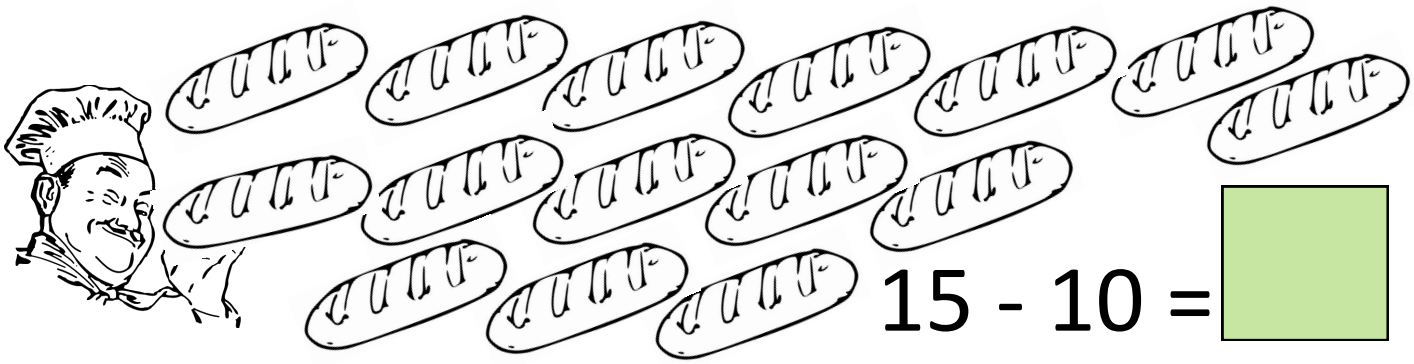

A baker had **fifteen** loaves of bread. **Ten** were sold.

How many loaves were left on the shelf?

15 - 10 =